12 out of 16
sheets displayed
in this preview

Money search (AU) 'A'

Find the row of coins that add up to the values indicated!

Find $4 in $1 coins

Find $2 in 50c coins

Name: Date:

Money search (AU) 'B'

Find the row of coins that add up to the values indicated!

Money search (AU) 'E'

Find the row of coins that add up to the values indicated!

Find 80c in 20c coins

Find 30c in 10c coins

Name: Date:

Money search (AU) 'F'

Find the row of coins that add up to the values indicated!

Money search (AU) 'G'

Find the row of coins that add up to the values indicated!

Find $1 in 50c coins

Find 60c in 20c coins

Name: Date:

Money search (AU) 'H'

Find the row of coins that add up to the values indicated!

Money search (AU) 'K'

Find the row of coins that add up to the values indicated!

Find 35c

Find $2.10

Name: Date:

Money search (AU) 'L'

Find the row of coins that add up to the values indicated!

Money search (AU) 'M'

Find the row of coins that add up to the values indicated!

Find $12.00 with 8 coins

Find $9.60 with 8 coins

Find $11.20 with 8 coins

Find $9.20 with 8 coins

Name: Date:

Money search (AU) 'N'

Find the row of coins that add up to the values indicated!

Find $3.75 with 6 coins

Find $6.00 with 6 coins

Find $2.60 with 6 coins

Find $5.25 with 6 coins

Money search (AU) Answers 1

A B C D E F

Money search (AU) Answers 2

J K L M N

Downloaded from BounceLearningKids.com
© Copyright Bounce Learning Kids

BOUNCE
LEARNING KIDS
Visual Learning Resources