11 out of 16 sheets displayed in this preview.

Money search (EU) 'A'

Find the row of coins that add up to the values indicated!

Find €8 in €2 coins

Find €1 in €1 coins

Name: Date:

Money search (EU) 'B'

Find the row of coins that add up to the values indicated!

Money search (EU) 'E'

Find the row of coins that add up to the values indicated!

Find €4 in €1 coins

Find 60¢ in 20¢ coins

Name: Date:

Money search (EU) 'H'

Find the row of coins that add up to the values indicated!

Money search (EU) 'J'

Find the row of coins that add up to the values indicated!

Find €5

Find €1.20

Name: Date:

Money search (EU) 'K'

Find the row of coins that add up to the values indicated!

Money search (EU) 'L'

Find the row of coins that add up to the values indicated!

Find 90¢

Find 80¢

Name: Date:

Money search (EU) 'M'

Find the row of coins that add up to the values indicated!

Find €5.70 with 8 coins

Find €6.50 with 8 coins

Find €12 with 8 coins

Money search (EU) 'N'

Find the row of coins that add up to the values indicated!

Find €1.70 with 6 coins

Find €2 with 6 coins

Find €2.20 with 6 coins

Find €3.20 with 6 coins

Name: Date:

Money search (EU) answers 1

A B C D E F G H I

Money search (EU) answers 2

J K L M

BOUNCE LEARNING KIDS

Visual Learning Resources